Name _____ Date _____

How Many Pies? #1

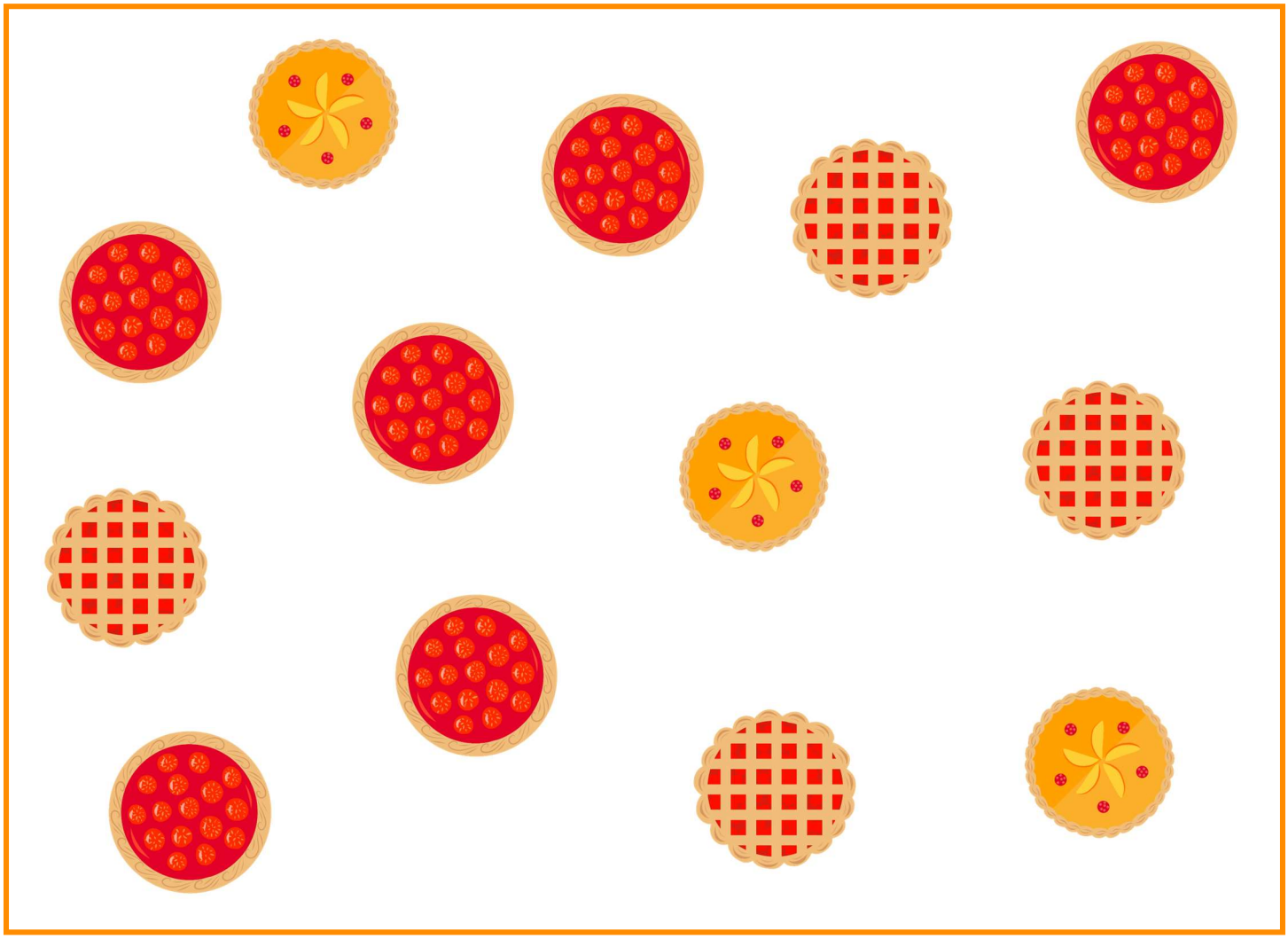

How many pies are in the box? Write the number of each type of pie. Then, write the total number of pies.

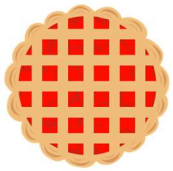 _____ _ _ _ _ _____

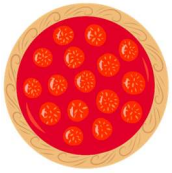 _____ _ _ _ _ _____

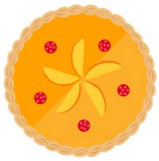 _____ _ _ _ _ _____

How many total pies are in the box above? _____ _ _ _ _ _ _____

© 2007 - 2024 Education.com